MY BUSY KID

COUNTING ON

Supplies required

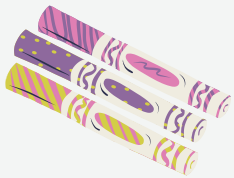

Marker

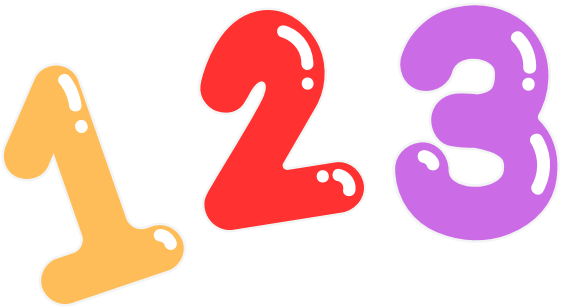

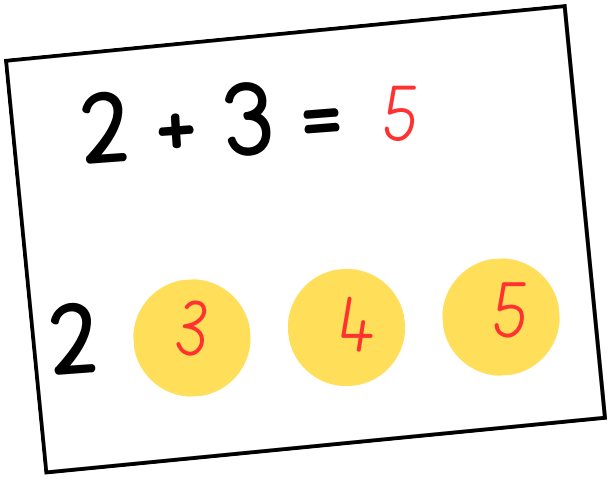

Skills at work

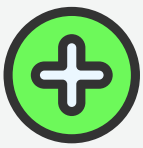

Counting & Addition

Discover more printables at my-busy-kid.com

MY BUSY KID

COUNTING ON

Steps to follow

1. Print all the pages of this printable pack.
2. Solve the addition equations by counting on and adding the numbers.
3. Use the dots given below the equation to count on and add the numbers.
4. Write the final answer in front of the equation.

2 + 3 = 2	3 + 3 = 3
2 + 1 = 2	3 + 2 = 3
2 + 2 = 2	3 + 1 = 3
4 + 3 = 4	4 + 2 = 4

Discover more printables at my-busy-kid.com

2 + 4 = 2	3 + 4 = 3
4 + 1 = 4	1 + 2 = 1
4 + 4 = 4	1 + 1 = 1
5 + 4 = 5	5 + 2 = 5

Discover more printables at my-busy-kid.com

2 + 5 = 2	3 + 5 = 3 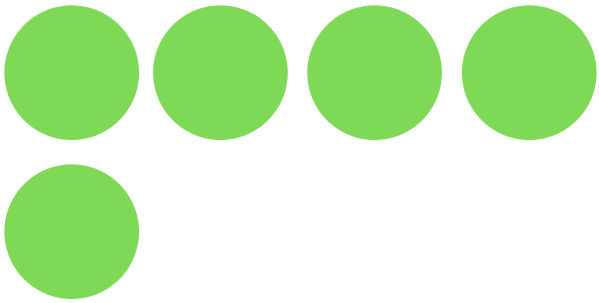
4 + 5 = 4 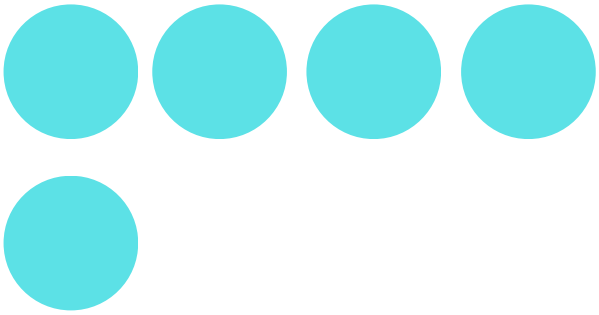	5 + 5 = 5 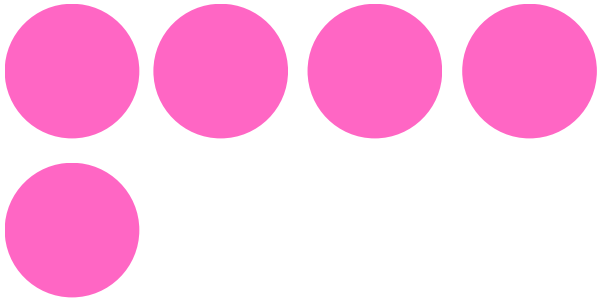
1 + 5 = 1 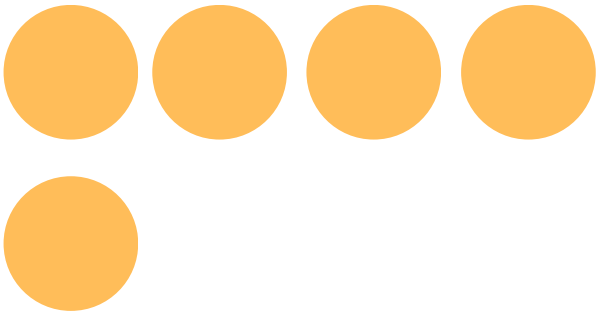	6 + 5 = 4 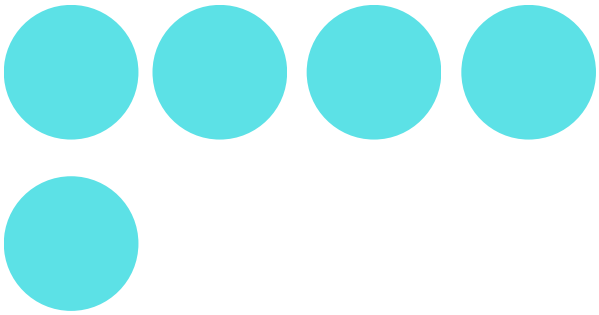

Discover more printables at my-busy-kid.com

7 + 6 = 7	8 + 6 = 8 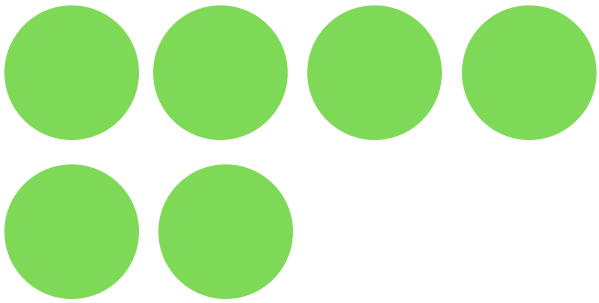
9 + 6 = 9 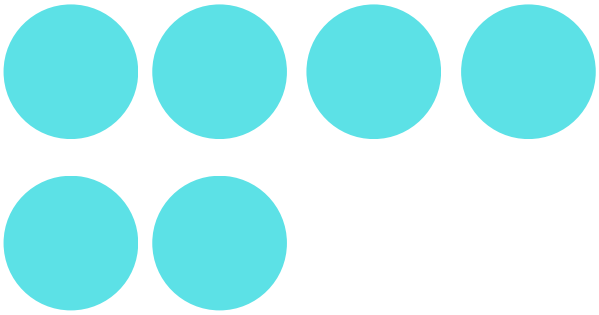	10 + 6 = 10 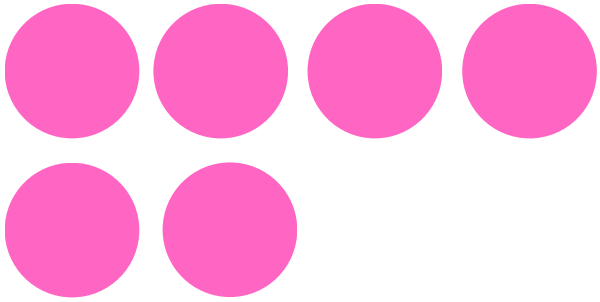
11 + 6 = 11 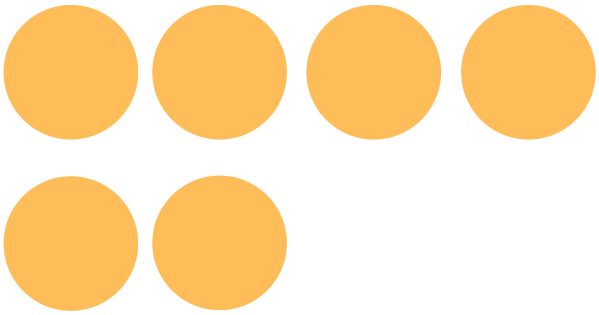	12 + 6 = 12 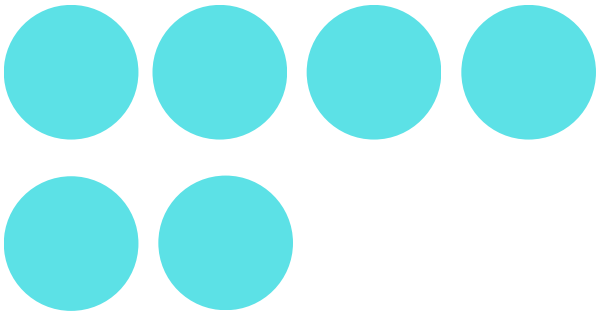

1 + 7 =

1

3 + 7 =

3

2 + 7 =

2

4 + 7 =

4

5 + 7 =

5

6 + 7 =

6

Discover more printables at my-busy-kid.com

7 + 7 = 7	9 + 7 = 9 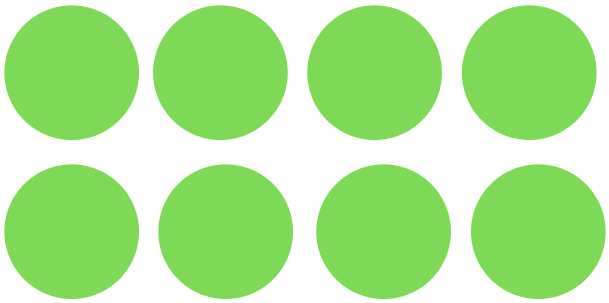
8 + 7 = 8 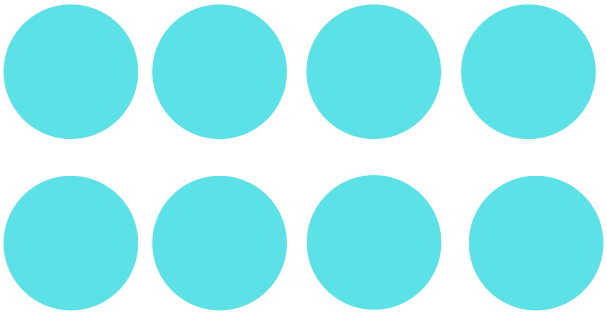	10 + 7 = 10 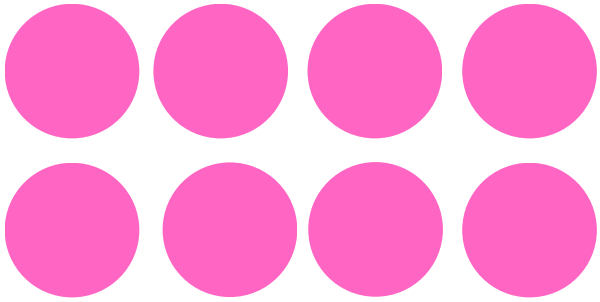
11 + 7 = 11 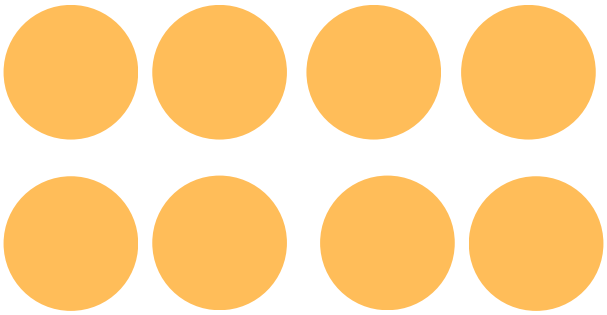	12 + 7 = 12 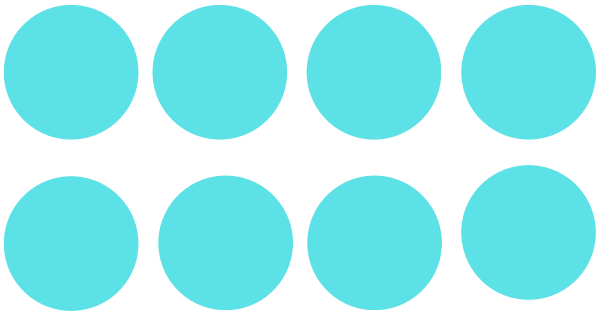

Discover more printables at my-busy-kid.com